Flashback 4

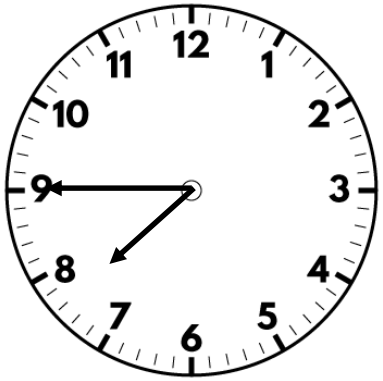

1)

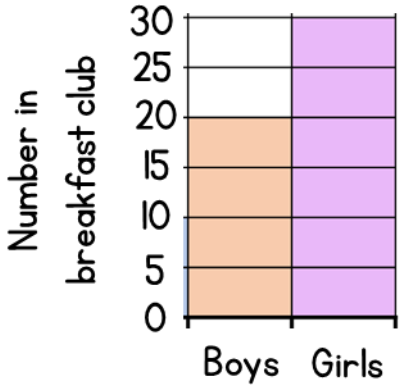

How many boys are in breakfast club?

2) One 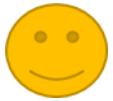 represents 5 people.

How many 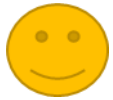 represent 40 people?

3) Divide 14 by 2

4) Find the sum of 4, 9 and 6

Flashback 4

Year 2 | Week 4 | Day 5

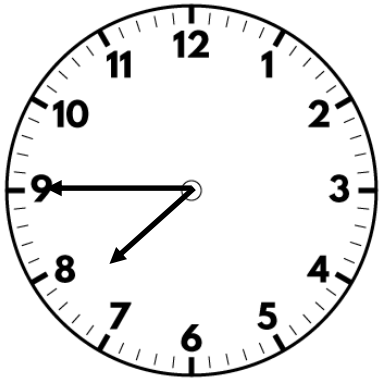

1)

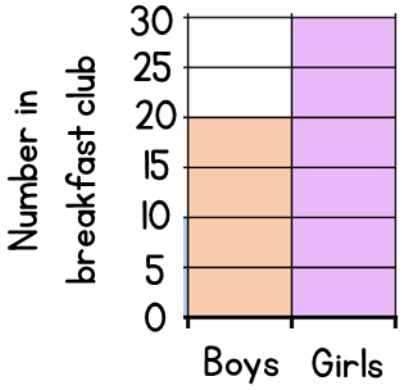

How many boys are in breakfast club?

20 boys

2) One 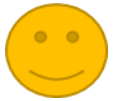 represents 5 people.

How many 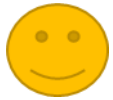 represent 40 people? 8

3) Divide 14 by 2 7

4) Find the sum of 4, 9 and 6 19

White Rose Maths